PHYS 1441 – Section 001
Lecture #14

Tuesday, July 7, 2015

Dr. Jaehoon Yu

- Linear Momentum
- Linear Momentum, Impulse and Forces
- Linear Momentum Conservation
- Linear Momentum Conservation
- Linear Momentum Conservation in a Two -body System
- Collisions; Elastic and Perfectly Inelastic

Today's homework is homework #9, due 11pm, Friday, July 10!!

Announcements

- Planetarium Extra Credit
  - Tape all ticket stubs on a sheet of paper
  - Tape one side of each ticket stub with the title on the surface so that I can see the signature on the other side
  - Put your name on the extra credit sheet
  - Bring the sheet coming Monday, July 13, at the final exam
- Quiz #4
  - Beginning of the class tomorrow, Wednesday, July 8
  - Covers CH 6.4 to what we finish today
  - Bring your calculator but DO NOT input formula into it!
    - Your phones or portable computers are NOT allowed as a replacement!
  - You can prepare a one 8.5x11.5 sheet (front and back) of **handwritten** formulae and values of constants for the exam ➔ no solutions, derivations or definitions!
    - No additional formulae or values of constants will be provided!
- Final exam
  - 10:30am – 12:30pm, Monday, July 13, in this room
  - Comprehensive exam, covers from CH1.1 – what we finish this Thursday, July 8, plus appendices A1 – A8
  - BYOF

Reminder: Special Project #6

- Make a list of the ***rated power*** of all electric and electronic devices at your home and compiled them in a table. (2 points each for the first 10 items and 1 point for each additional item.)
  - What is an item?
    - Similar electric devices count as one item.
      - All light bulbs make up one item, computers another, refrigerators, TVs, dryers (hair and clothes), electric cooktops, heaters, microwave ovens, electric ovens, dishwashers, etc.
      - All you have to do is to count add all wattages of the light bulbs together as the power of the item
- Estimate the **cost of electricity** for each of the items (taking into account the number of hours you use the device) on the table using the electricity cost per kWh of the power company that serves you and put them in a separate column in the above table for each of the items. (2 points each for the first 10 items and 1 point each additional items). Clearly write down what the unit cost of the power is per kWh above the table.
- Estimate the the total amount of energy in Joules and the total electricity cost ***per month*** and ***per year*** for your home. (5 points)
- Due: Beginning of the class Monday, July 13

Special Project Spread Sheet

PHYS1441-001, Summer 15, Special Project #6

Download this spread sheet from URL: http://www-hep.uta.edu/~yu/teaching/summer15-1441-001/

Just click the file with the name: sp6-spreadsheet.xlsx

Write down at the top your name and the charge per kwh by your electricity company

Item Names	Rated power (W)	Number of devices	Average usage: Number of Hours per day	Daily			Monthly			Yearly		
				Power Consumption (kWh)	Energy Usage (J)	Energy cost ($)	Power Consumption (kWh)	Energy Usage (J)	Energy cost ($)	Power Consumption (kWh)	Energy Usage (J)	Energy cost ($)
Light Bulbs	30, 40, 60, 100, etc	40										
Heaters												
Fans												
Air Conditioner												
Fridgers, Freezers												
Computers												
Game consoles												
Total				0	0	0	0	0	0	0	0	0

Linear Momentum

The principle of energy conservation can be used to solve problems that are harder to solve just using Newton's laws. It is used to describe motion of an object or a system of objects.

A new concept of linear momentum can also be used to solve physical problems, especially the problems involving collisions of objects.

Linear momentum of an object whose mass is m and is moving at the velocity of $\vec{v}$ *is defined as*

$$\vec{p} \equiv m\vec{v}$$

What can you tell from this definition about momentum?

1. *Momentum is a vector quantity.*
2. *The heavier the object the higher the momentum*
3. *The higher the velocity the higher the momentum*
4. *Its unit is kg.m/s*

What else can use see from the definition? Do you see force?

The change of momentum in a given time interval

$$\frac{\Delta\vec{p}}{\Delta t} = \frac{m\vec{v} - m\vec{v}_0}{\Delta t} = \frac{m\left(\vec{v} - \vec{v}_0\right)}{\Delta t} = m\frac{\Delta\vec{v}}{\Delta t} = m\vec{a} = \sum \vec{F}$$

Impulse and Linear Momentum

Net force causes change of momentum ➔ Newton's second law

$$\bar{\vec{F}} = \frac{\Delta\vec{p}}{\Delta t} \Rightarrow \Delta\vec{p} = \bar{\vec{F}}\Delta t$$

The quantity impulse is defined as the change of momentum

$$\vec{J} = \Delta\vec{p} = \vec{p}_f - \vec{p}_i = m\vec{v}_f - m\vec{v}_0$$

So what do you think the impulse is?

Effect of the force $\mathbf{F}$ *acting on an object over the time interval* $\Delta t = t_f - t_i$ *is equal to the change of the momentum of the object caused by that force. The Impulse is the degree of which an external force changes an object's momentum.*

The above statement is called the impulse-momentum theorem and is equivalent to Newton's second law.

What are the dimension and unit of Impulse? What is the direction of an impulse vector?

Defining a time-averaged force

$$\bar{\vec{F}} \equiv \frac{1}{\Delta t}\sum_i \vec{F}_i \Delta t_i$$

Impulse can be rewritten

$$\vec{J} \equiv \bar{\vec{F}}\Delta t$$

If force is constant

$$\vec{J} \equiv \vec{F}\Delta t$$

Impulse is a vector quantity!!

Impulse

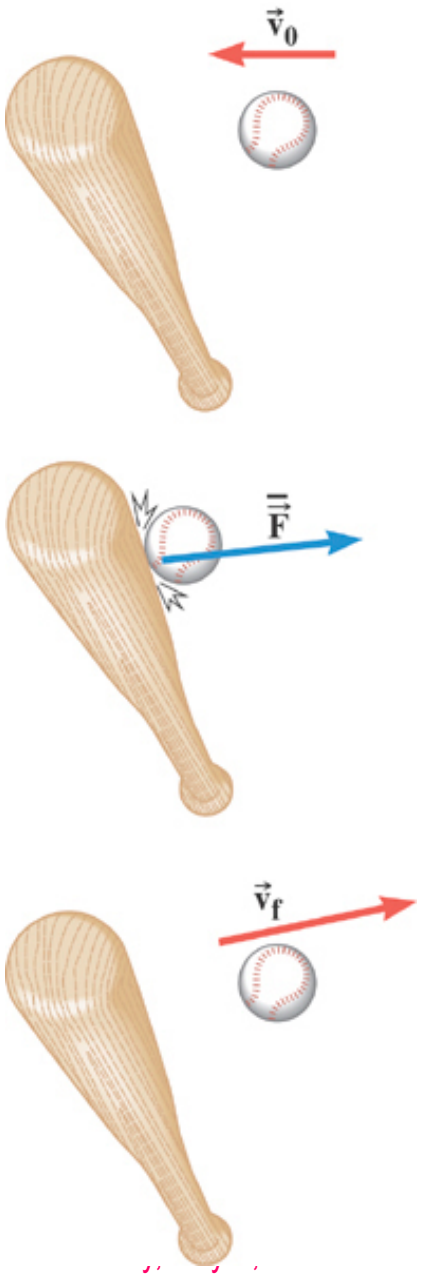

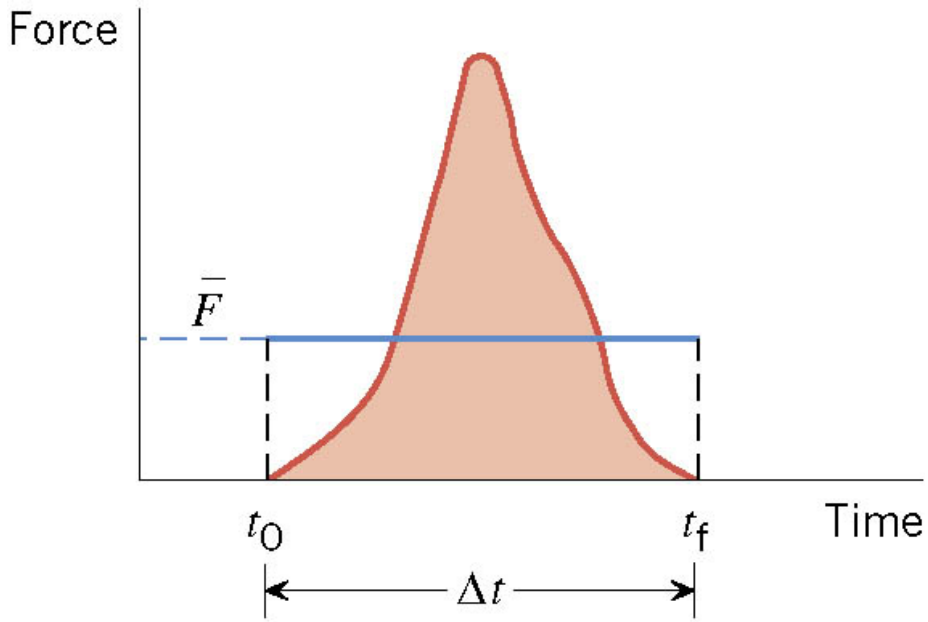

(b)

There are many situations in which the force on an object is not constant.

Ball Hit by a Bat

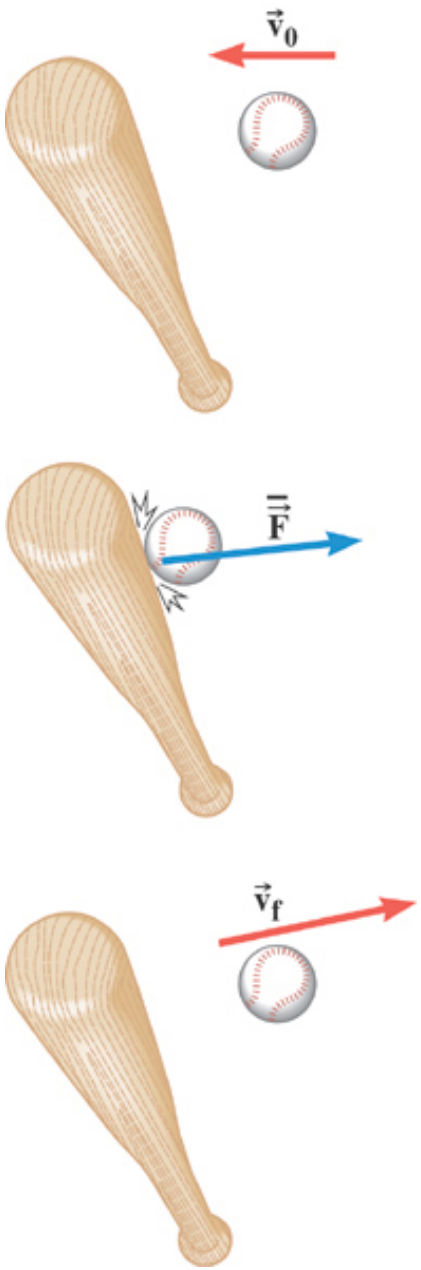

$$\bar{\vec{a}} = \frac{\vec{v}_f - \vec{v}_o}{\Delta t}$$

$$\sum \bar{\vec{F}} = m\bar{\vec{a}}$$

$$\sum \bar{\vec{F}} = \frac{m\vec{v}_f - m\vec{v}_o}{\Delta t}$$

Multiply either side by Δt

$$\left(\sum \bar{\vec{F}}\right)\Delta t = m\vec{v}_f - m\vec{v}_o = \vec{J}$$

Ex. A Well-Hit Ball

A baseball (m=0.14kg) has an initial velocity of $\mathbf{v_0}$= - 38m/s as it approaches a bat. We have chosen the direction of approach as the negative direction. The bat applies an average force F that is much larger than the weight of the ball, and the ball departs from the bat with a final velocity of $\mathbf{v_f}$=+58m/s. (a) determine the impulse applied to the ball by the bat. (b) Assuming that the time of contact is $\Delta t=1.6\times10^{-3}$s, find the average force exerted on the ball by the bat.

What are the forces involved in this motion? The force by the bat and the force by the gravity. Since the force by the bat is much greater than the weight, we ignore the ball's weight.

(a) Using the impulse-momentum theorem

$$\vec{J} = \Delta\vec{p} = m\vec{v}_f - m\vec{v}_0$$

$$= 0.14\times58 - 0.14\times(-38) = +13.4 kg\cdot m/s$$

(b)Since the impulse and the time during which the contact occurs are known, we can compute the average force exerted on the ball during the contact

$$\vec{J} = \bar{\vec{F}}\Delta t \quad \Rightarrow \quad \bar{\vec{F}} = \frac{\vec{J}}{\Delta t} = \frac{+13.4}{1.6\times10^{-3}} = +8400N$$

How large is this force? $\left|\vec{W}\right| = mg = 0.14\cdot9.8 = 1.37N \Rightarrow \left|\bar{\vec{F}}\right| = \frac{8400}{1.37}\left|\vec{W}\right| = 6131\left|\vec{W}\right|$

Example on Impulse

(a)

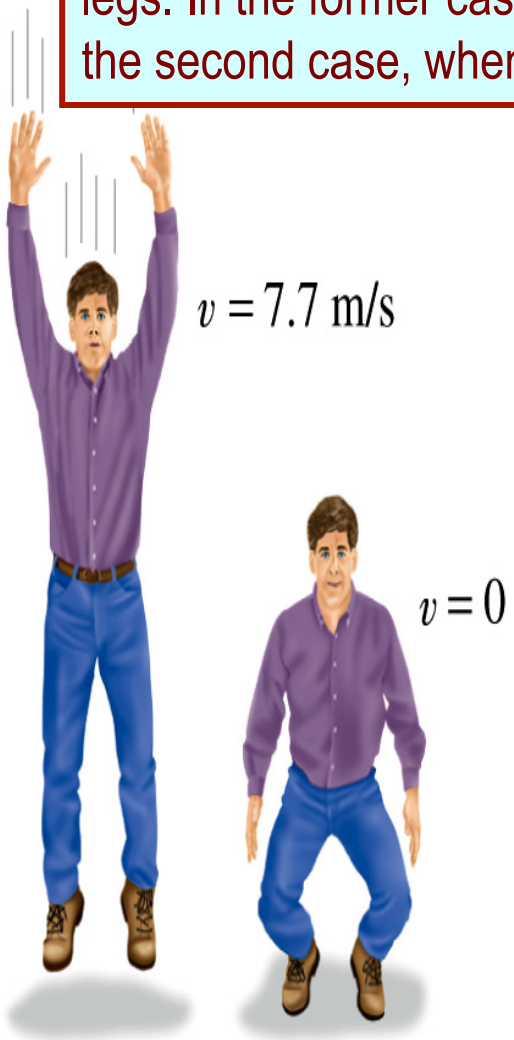

Calculate the impulse experienced when a 70 kg person lands on a firm ground after jumping from a height of 3.0 m. Then estimate the average force exerted on the person's feet by the ground, if the landing is (b) stiff-legged and (c) with bent legs. In the former case, assume the body moves 1.0cm during the impact, and in the second case, when the legs are bent, about 50 cm.

We don't know the force. How do we do this?

Obtain velocity of the person just before striking the ground.

$$KE = -\Delta PE \qquad \frac{1}{2}mv^2 = -mg\left(y - y_i\right) = mgy_i$$

Solving the above for velocity v, we obtain

$$v = \sqrt{2gy_i} = \sqrt{2 \cdot 9.8 \cdot 3} = 7.7 m/s$$

Then as the person strikes the ground, the momentum becomes 0 quickly giving the impulse

$$\vec{J} = \overline{\vec{F}}\Delta t = \Delta\vec{p} = \vec{p}_f - \vec{p}_i = 0 - m\vec{v} =$$

$$= -70kg \cdot 7.7m/s\,\vec{j} = -540\,\vec{j}N \cdot s$$

Example cont'd

In coming to rest, the body decelerates from 7.7m/s to 0m/s in a distance d=1.0cm=0.01m.

The average speed during this period is $\bar{v} = \frac{0 + v_i}{2} = \frac{7.7}{2} = 3.8 m/s$

The time period the collision lasts is $\Delta t = \frac{d}{\bar{v}} = \frac{0.01m}{3.8m/s} = 2.6 \times 10^{-3} s$

Since the magnitude of impulse is $\left|\vec{J}\right| = \left|\vec{\bar{F}}\Delta t\right| = 540 N \cdot s$

The magnitude of the average force on the feet during this landing is $\bar{F} = \frac{J}{\Delta t} = \frac{540}{2.6 \times 10^{-3}} = 2.1 \times 10^5 N$

How large is this average force? $Weight = 70kg \cdot 9.8m/s^2 = 6.9 \times 10^2 N$

$$\bar{F} = 2.1 \times 10^5 N = 304 \times 6.9 \times 10^2 N = 304 \times Weight$$

If landed in stiff legged, the feet must sustain 300 times the body weight. The person will likely break his leg.

For bent legged landing: $\Delta t = \frac{d}{\bar{v}} = \frac{0.50m}{3.8m/s} = 0.13s$

$$\bar{F} = \frac{540}{0.13} = 4.1 \times 10^3 N = 5.9 Weight$$

Linear Momentum and Forces

$$\sum \vec{F} = \frac{\Delta \vec{p}}{\Delta t}$$

What can we learn from this force-momentum relationship?

- The rate of the change of particle's momentum is the same as the net force exerted on it.
- When the net force is 0, the particle's linear momentum is a constant as a function of time.
- If a particle is isolated, the particle experiences no net force. Therefore its momentum does not change and is conserved.

Something else we can do with this relationship. What do you think it is?

The relationship can be used to study the case where the mass changes as a function of time.

$$\sum \vec{F} = \frac{\Delta \vec{p}}{\Delta t} = \frac{\Delta\left(m\vec{v}\right)}{\Delta t} = \frac{\Delta m}{\Delta t}\vec{v} + m\frac{\Delta \vec{v}}{\Delta t}$$

Can you think of a few cases like this?

Motion of a meteorite

Motion of a rocket

Conservation of Linear Momentum in a Two Particle System

Consider an isolated system of two particles that do not have any external forces exerting on it. What is the impact of Newton's 3rd Law?

If particle#1 exerts a force on particle #2, there must be a reaction force that the particle #2 exerts on #1. Both the forces are internal forces, and the net force in the entire SYSTEM is ***still 0****.*

Now how would the momenta of these particles look like?

Let say that the particle #1 has momentum $\mathbf{p_1}$ *and #2 has* $\mathbf{p_2}$ *at some point of time.*

Using momentum-force relationship

$$\vec{F}_{21} = \frac{\Delta\vec{p}_1}{\Delta t} \quad \text{and} \quad \vec{F}_{12} = \frac{\Delta\vec{p}_2}{\Delta t}$$

And since the net force of this system is 0

$$\sum \vec{F} = \vec{F}_{12} + \vec{F}_{21} = \frac{\Delta\vec{p}_2}{\Delta t} + \frac{\Delta\vec{p}_1}{\Delta t} = \frac{\Delta}{\Delta t}\left(\vec{p}_2 + \vec{p}_1\right) = 0$$

Therefore

$$\vec{p}_2 + \vec{p}_1 = const$$

The total linear momentum of the system is conserved!!!

Linear Momentum Conservation

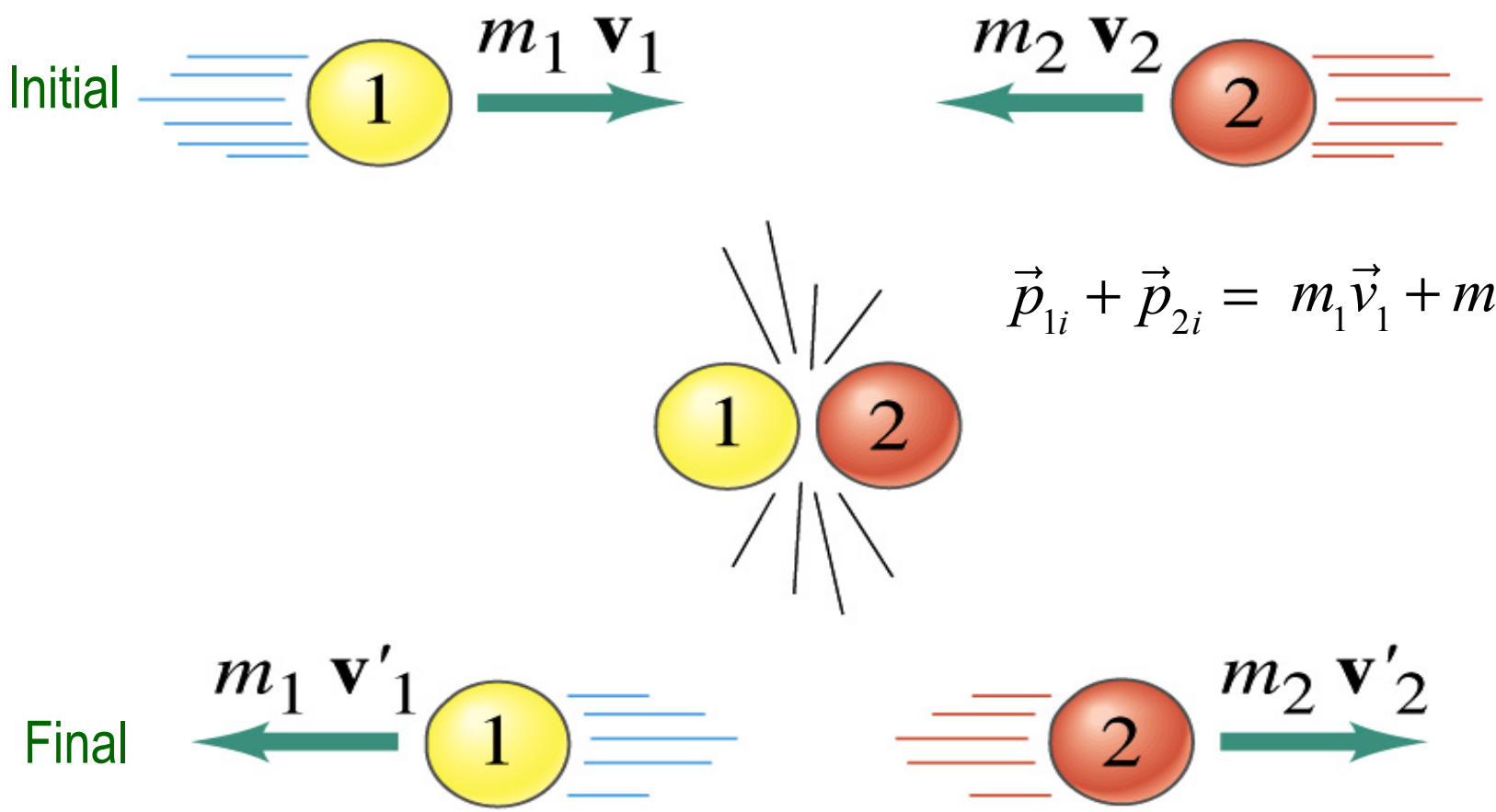

$$\vec{p}_{1i} + \vec{p}_{2i} = m_1\vec{v}_1 + m_2\vec{v}_2$$

$$\vec{p}_{1f} + \vec{p}_{2f} = m_1\vec{v}'_1 + m_2\vec{v}'_2$$

$$\vec{p}_{1i} + \vec{p}_{2i} = \vec{p}_{1f} + \vec{p}_{2f}$$

More on Conservation of Linear Momentum in a Two Body System

From the previous slide we've learned that the total momentum of the system is conserved if no external forces are exerted on the system.

$$\sum \vec{p} = \vec{p}_2 + \vec{p}_1 = const$$

What does this mean?

As in the case of energy conservation, this means that the total vector sum of all momenta in the system is the same before and after any interactions

Mathematically this statement can be written as

$$\vec{p}_{2i} + \vec{p}_{1i} = \vec{p}_{2f} + \vec{p}_{1f}$$

$$\sum_{system} P_{xi} = \sum_{system} P_{xf} \qquad \sum_{system} P_{yi} = \sum_{system} P_{yf} \qquad \sum_{system} P_{zi} = \sum_{system} P_{zf}$$

This can be generalized into the conservation of linear momentum in many particle systems.

Whenever two or more particles in an ***isolated system*** *interact, the total momentum of the system remains constant.*

How do we apply momentum conservation?

1. Define your system by deciding which objects would be included in it.
2. Identify the internal and external forces with respect to the system.
3. Verify that the system is isolated.
4. Set the final momentum of the system equal to its initial momentum. Remember that momentum is a vector.

Ex. Ice Skaters

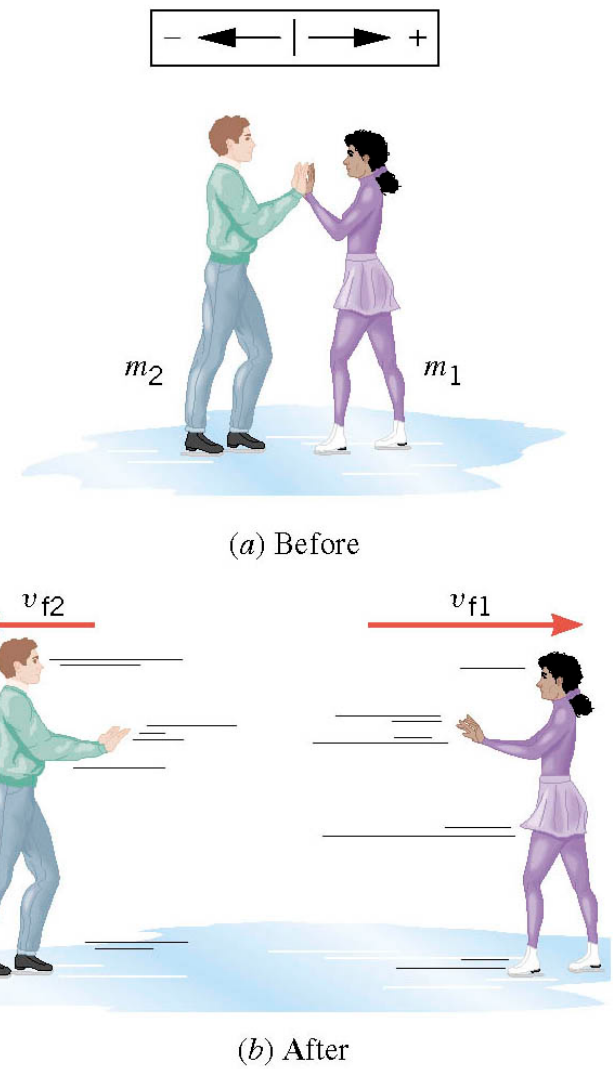

Starting from rest, two skaters push off against each other on ice where friction is negligible. One is a 54-kg woman and one is a 88-kg man. The woman moves away with a velocity of +2.5 m/s. Find the recoil velocity of the man.

No net external force ➔ momentum conserved

$$\vec{\mathbf{P}}_{\mathbf{f}} = \vec{\mathbf{P}}_{\mathbf{o}}$$

$$m_1 v_{f1} + m_2 v_{f2} = 0$$

Solve for V_{f2}

$$v_{f2} = -\frac{m_1 v_{f1}}{m_2}$$

$$v_{f2} = -\frac{(54\ \text{kg})(+2.5\ \text{m/s})}{88\ \text{kg}} = -1.5\ \text{m/s}$$

(a) Before

(b) After

Collisions

Generalized collisions must cover not only the physical contact but also the collisions without physical contact such as that of electromagnetic ones in a microscopic scale.

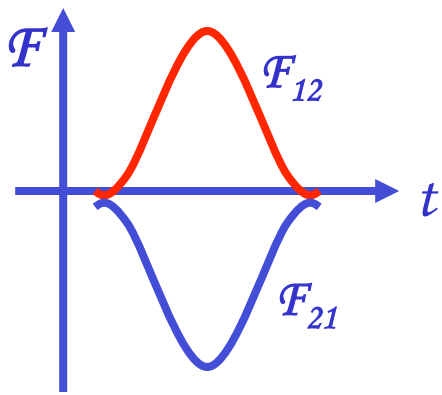

Consider a case of a collision between a proton on a helium ion.

The collisions of these ions never involve physical contact because the electromagnetic repulsive force between these two become great as they get closer causing a collision.

Assuming no external forces, the force exerted on particle 1 by particle 2, $\mathcal{F}_{21}$, changes the momentum of particle 1 by

$$\Delta\vec{p}_1 = \vec{F}_{21}\Delta t$$

Likewise for particle 2 by particle 1

$$\Delta\vec{p}_2 = \vec{F}_{12}\Delta t$$

Using Newton's 3rd law we obtain

$$\Delta\vec{p}_2 = \vec{F}_{12}\Delta t = -\vec{F}_{21}\Delta t = -\Delta\vec{p}_1$$

So the momentum change of the system in the collision is 0, and the momentum is conserved

$$\Delta\vec{p} = \Delta\vec{p}_1 + \Delta\vec{p}_2 = 0$$

$$\vec{p}_{system} = \vec{p}_1 + \vec{p}_2 = \text{constant}$$

Elastic and Inelastic Collisions

Momentum is conserved in any collisions as long as external forces are negligible.

Collisions are classified as elastic or inelastic based on whether the ***kinetic energy is conserved, meaning whether the KE is the same*** *before and after the collision.*

Elastic Collision	*A collision in which the total kinetic energy and momentum are the same before and after the collision.*
Inelastic Collision	*A collision in which the total kinetic energy is not the same before and after the collision, but momentum is.*

Two types of inelastic collisions: Perfectly inelastic and inelastic

Perfectly Inelastic: *Two objects stick together after the collision, moving together at a certain velocity.*

Inelastic: *Colliding objects do not stick together after the collision but some kinetic energy is lost.*

Note: Momentum is constant in all collisions but kinetic energy is only in elastic collisions.

Elastic and Perfectly Inelastic Collisions

In perfectly inelastic collisions, the objects stick together after the collision, moving together. Momentum is conserved in this collision, so the final velocity of the stuck system is

$$m_1\vec{v}_{1i} + m_2\vec{v}_{2i} = (m_1 + m_2)\vec{v}_f$$

$$\boxed{\vec{v}_f = \frac{m_1\vec{v}_{1i} + m_2\vec{v}_{2i}}{(m_1 + m_2)}}$$

How about the elastic collision?

$$m_1\vec{v}_{1i} + m_2\vec{v}_{2i} = m_1\vec{v}_{1f} + m_2\vec{v}_{2f}$$

In elastic collisions, both the momentum and the kinetic energy are conserved. Therefore, the final speeds in an elastic collision can be obtained in terms of initial velocities as

$$\frac{1}{2}m_1v_{1i}^2 + \frac{1}{2}m_2v_{2i}^2 = \frac{1}{2}m_1v_{1f}^2 + \frac{1}{2}m_2v_{2f}^2$$

$$m_1\left(v_{1i}^2 - v_{1f}^2\right) = m_2\left(v_{2i}^2 - v_{2f}^2\right)$$

$$m_1\left(v_{1i} - v_{1f}\right)\left(v_{1i} + v_{1f}\right) = m_2\left(v_{2i} - v_{2f}\right)\left(v_{2i} + v_{2f}\right)$$

From momentum conservation above

$$m_1\left(v_{1i} - v_{1f}\right) = m_2\left(v_{2i} - v_{2f}\right)$$

$$\boxed{v_{1f} = \left(\frac{m_1 - m_2}{m_1 + m_2}\right)v_{1i} + \left(\frac{2m_2}{m_1 + m_2}\right)v_{2i}}$$

$$\boxed{v_{2f} = \left(\frac{2m_1}{m_1 + m_2}\right)v_{1i} + \left(\frac{m_1 - m_2}{m_1 + m_2}\right)v_{2i}}$$

What happens when the two masses are the same?

Ex. 7.9

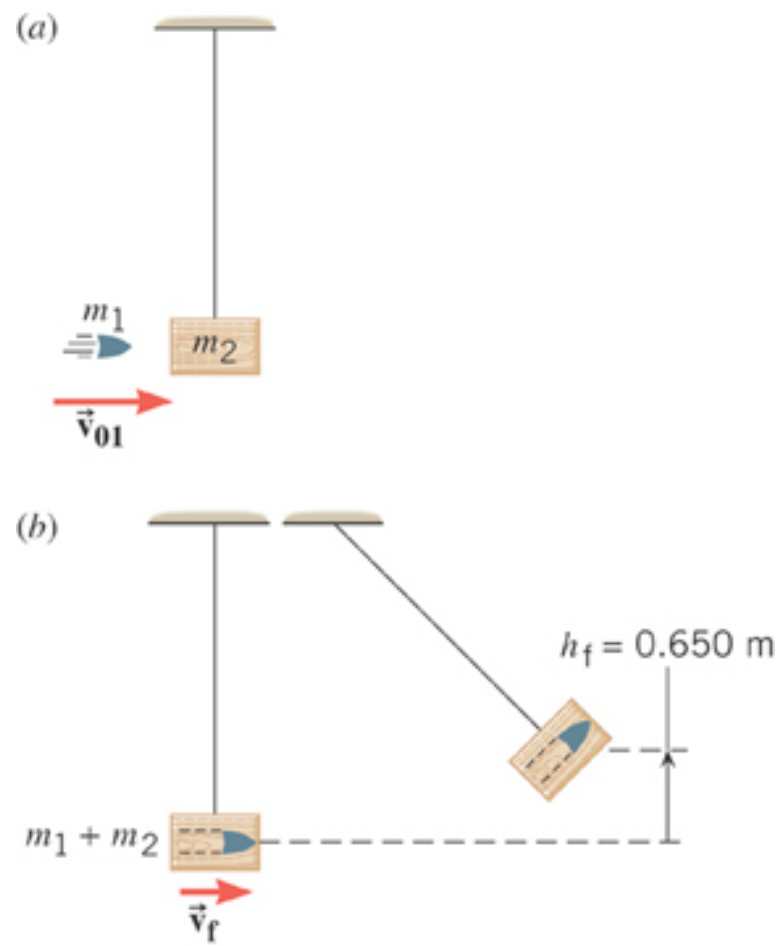

A Ballistic Pendulum

The mass of the block of wood is 2.50-kg and the mass of the bullet is 0.0100-kg. The block swings to a maximum height of 0.650 m above the initial position. Find the initial velocity of the bullet.

What kind of collision? Perfectly inelastic collision

No net external force ➔ momentum conserved

$$m_1 v_{f1} + m_2 v_{f2} = m_1 v_{01} + m_2 v_{02}$$

$$(m_1 + m_2)\, v_f = m_1 v_{01}$$

Solve for V_{01}

$$v_{01} = \frac{(m_1 + m_2)\, v_f}{m_1}$$

What do we not know? The final speed!!

How can we get it? Using the mechanical energy conservation!

Ex. A Ballistic Pendulum, cnt'd

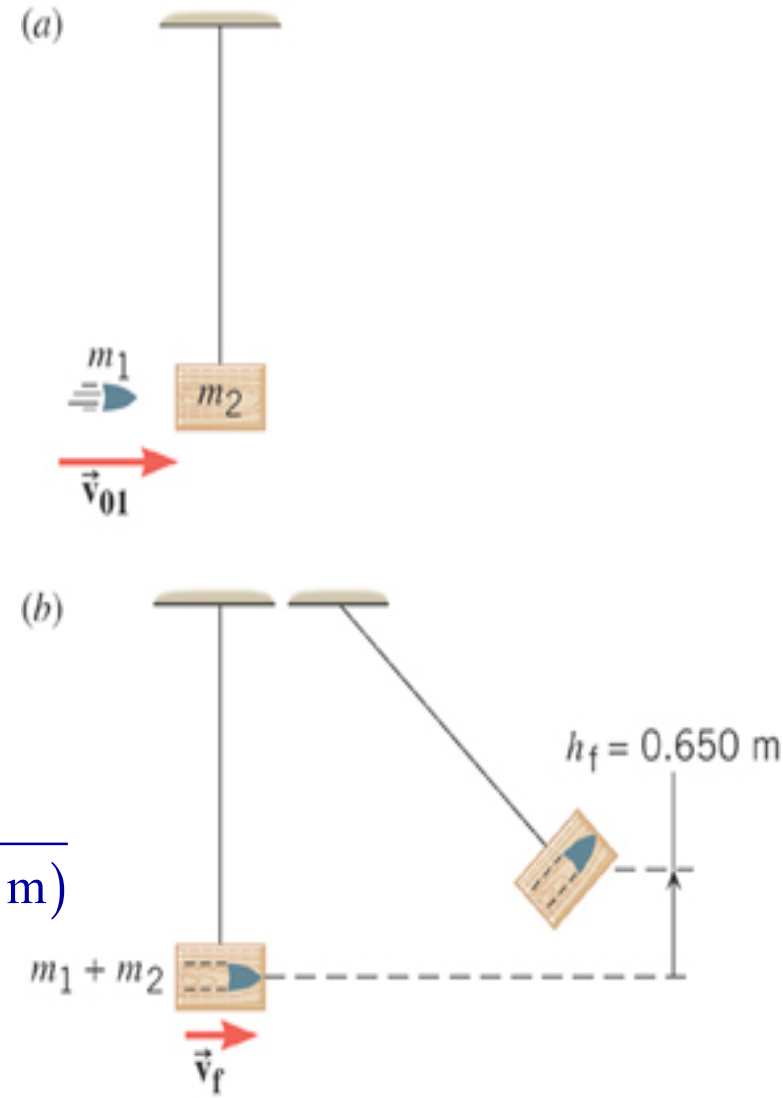

Now using the mechanical energy conservation

$$\tfrac{1}{2}mv^2 = mgh$$

$$\cancel{(m_1+m_2)}gh_f = \tfrac{1}{2}\cancel{(m_1+m_2)}v_f^2$$

$$gh_f = \tfrac{1}{2}v_f^2$$

Solve for V_f

$$v_f = \sqrt{2gh_f} = \sqrt{2\left(9.80\,\mathrm{m/s^2}\right)\left(0.650\ \mathrm{m}\right)}$$

Using the solution obtained previously, we obtain

$$v_{01} = \frac{(m_1+m_2)v_f}{m_1} = \frac{(m_1+m_2)\sqrt{2gh_f}}{m_1}$$

$$= \left(\frac{0.0100\ \mathrm{kg}+2.50\ \mathrm{kg}}{0.0100\ \mathrm{kg}}\right)\sqrt{2\left(9.80\,\mathrm{m/s^2}\right)\left(0.650\ \mathrm{m}\right)}$$

$$= +896\,\mathrm{m/s}$$